# Golf Shot

Thursday, March 27, 2014
7:18 AM

## A2 ARE GRAPHS JUST PICTURES?

**Golf Shot**

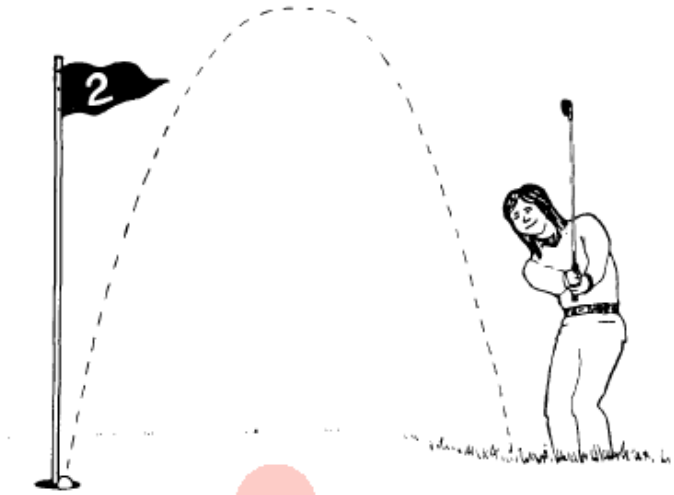


How does the speed of the ball change as it flies through the air in this amazing golf shot?

* Discuss this situation with your neighbour, and write down a clear description stating how you both think the speed of the golf ball changes.

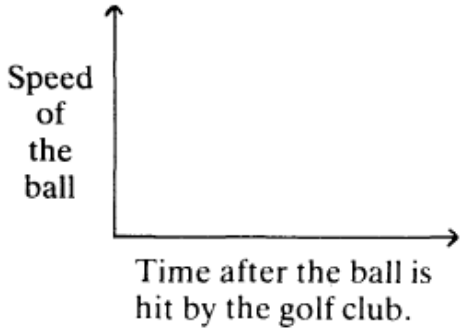

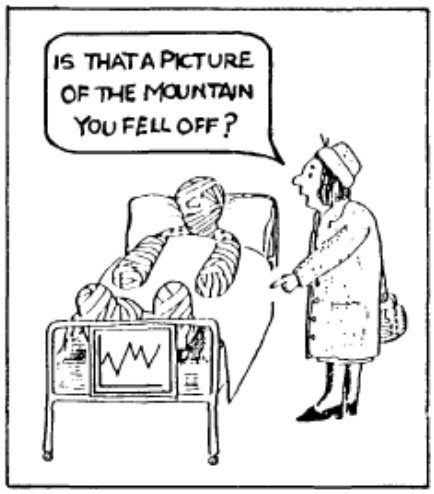

* Now sketch a rough graph to illustrate your description:

1

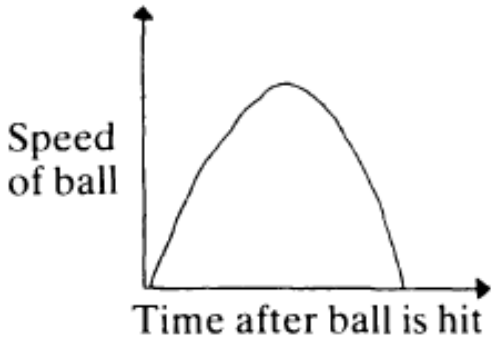

Peter attempted the golf question and produced a graph like this:

* Comment on it.
* Can you suggest *why* Peter drew his graph like this?
* Can you see any connection between Peter's attempt and the cartoon on page 1?